Name _____ 25.1.21

STATISTICS – TALLY MARKS

Take a look at today's video, where you can learn about making and counting tally marks.

https://youtu.be/vNKKwRu6KMg

Now you can complete the learning below.

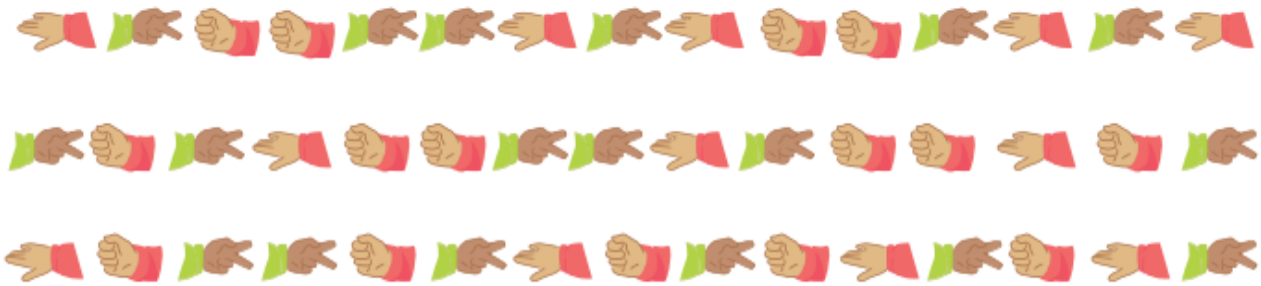

More children play the game. Here are the results.

a) Create a tally chart to show how many of each is shown.

b) Which choice was the most popular?

Which choice was the least popular?

Choice	Tally	Number
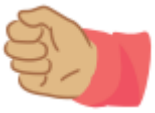		
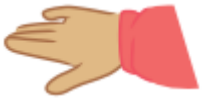		
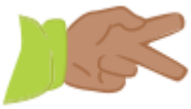		

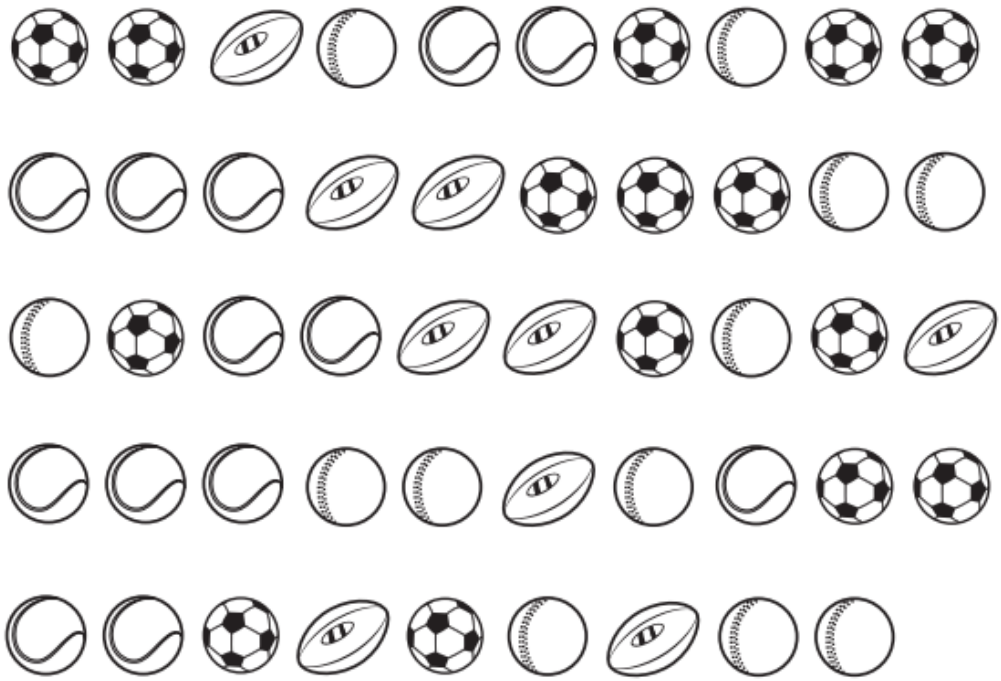

Children in Year 2 were asked about their favourite sport.

Complete the tally chart to show the results.

Sport	Tally	Number
football		
rugby		
tennis		
cricket		

Write a question you could ask about the tally chart. These words might help you.

most *least* *popular* *difference* *how many*

_____

_____

_____