Counting sets

Can you write a number sentence for these pictures remember to count in 2's, 5's or 10's

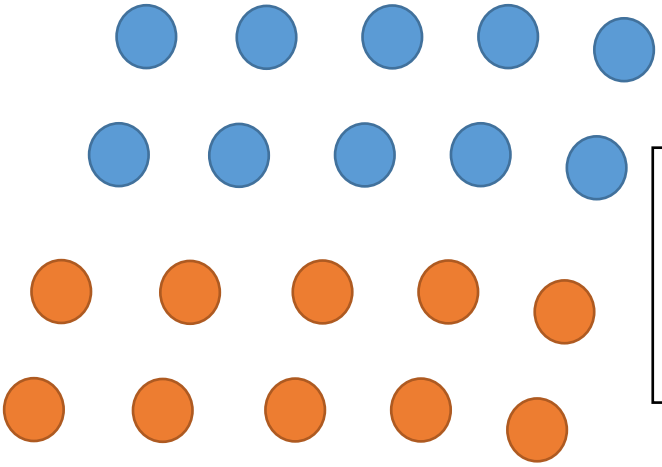

10 + 10 =

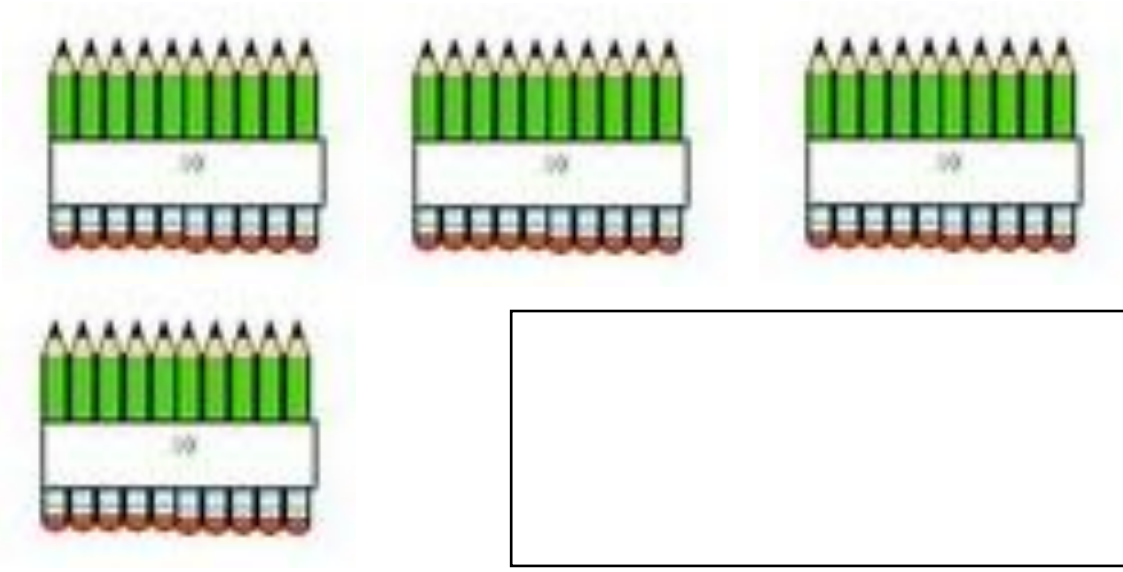

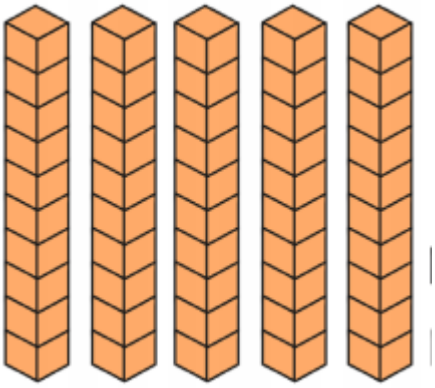

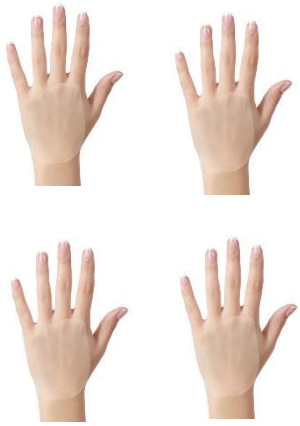

5 + 5 + 5 + 5 =

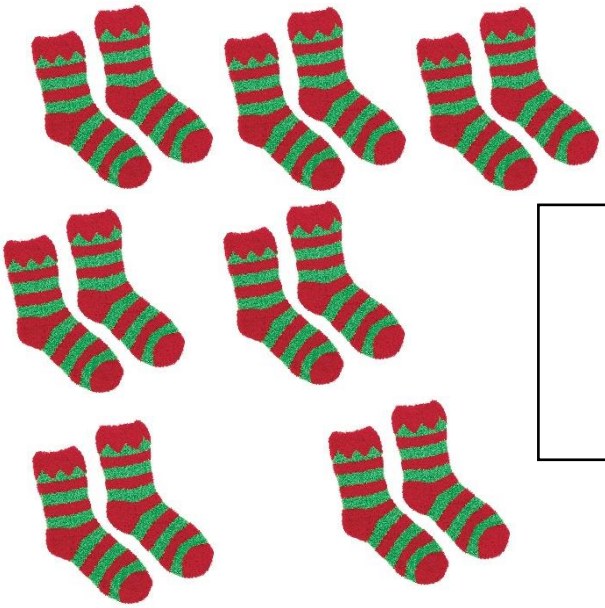

2 + 2 + 2 + 2 + 2 + 2 + 2 =

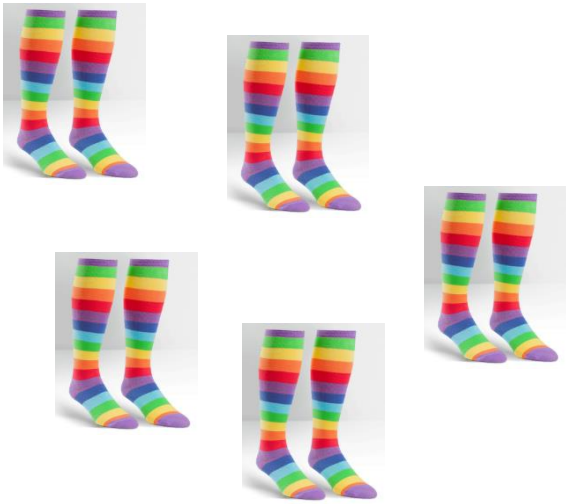