Counting in sets

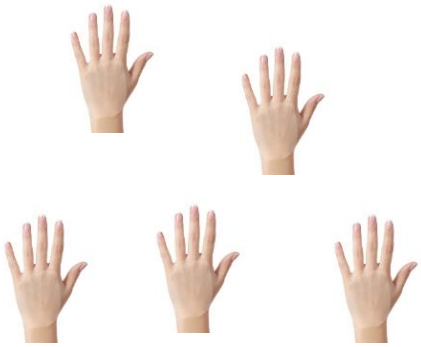

Can you write the number sentences for these sets? Use the greater than and less than symbols to show which is bigger (> <). To help you remember the symbols here is a link to the Gator song https://www.youtube.com/watch?v=M6Efzu2slaI The first one has been done for you, use it to help you complete the rest.

5 + 5 + 5 + 5 + 5 =

>

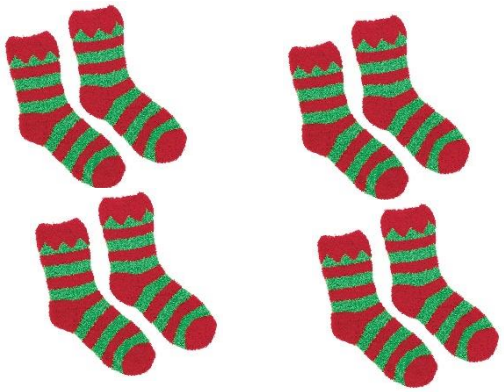

2 + 2 + 2 + 2 =

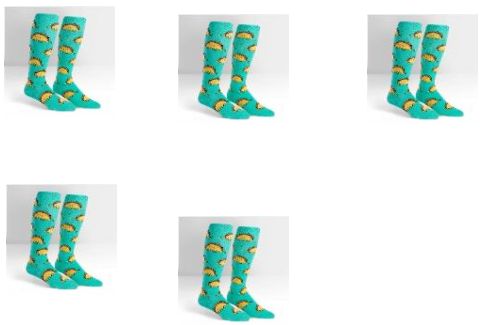

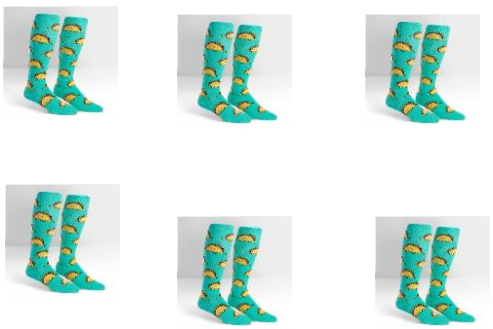

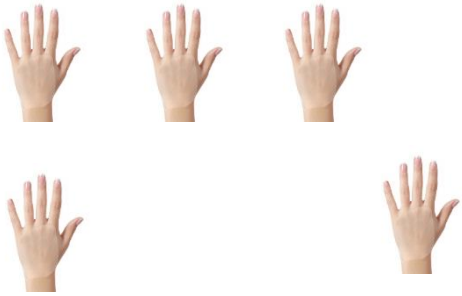

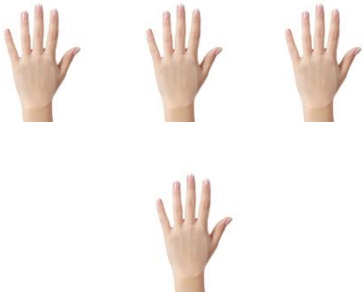

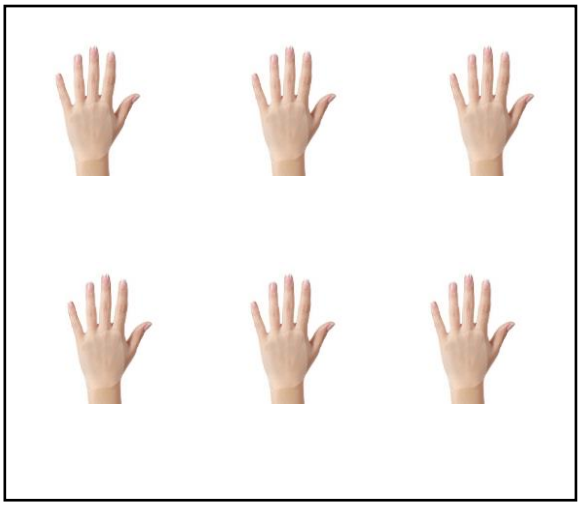

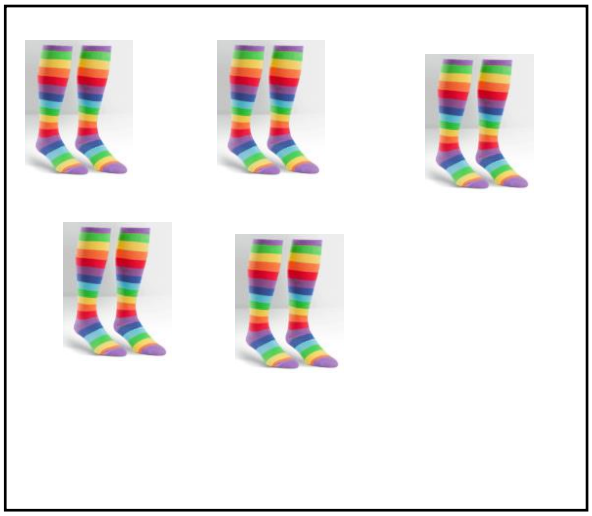

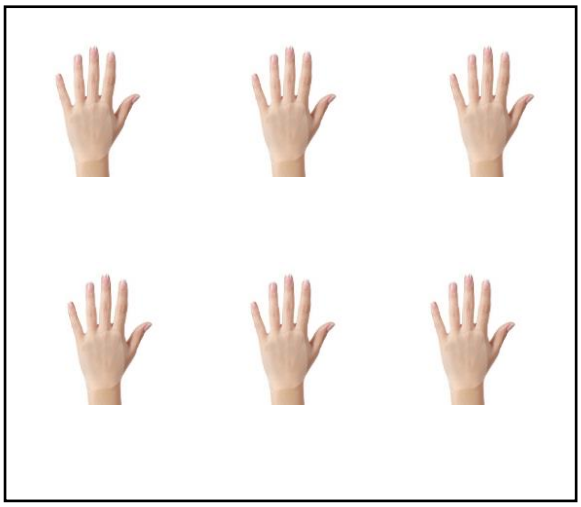

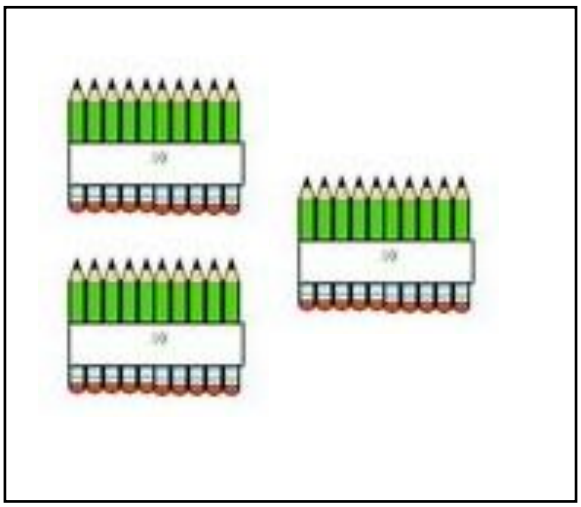

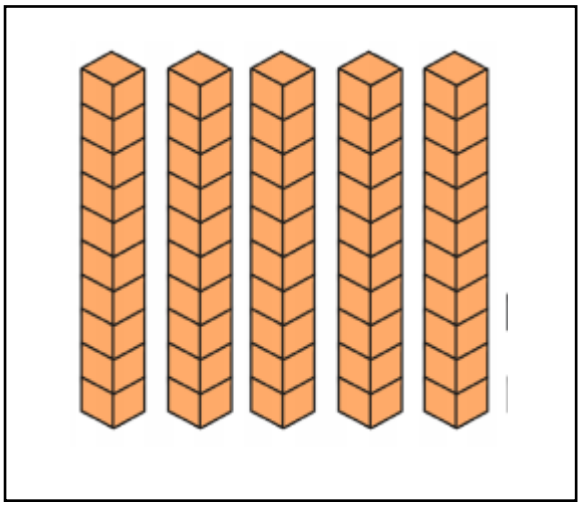

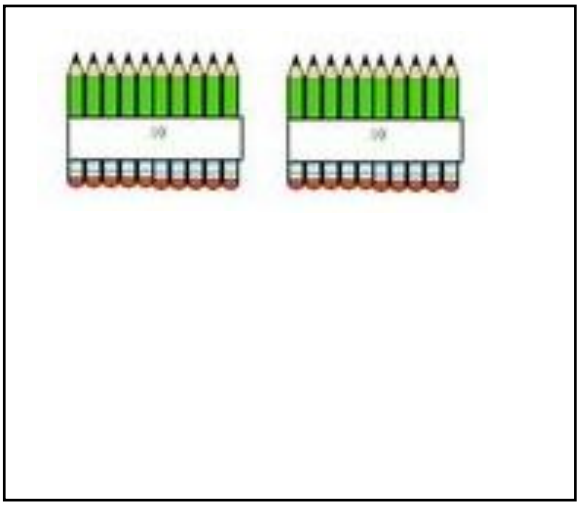