Repeated addition

Look at these groups of objects can you write the number sentence to match? There are some repeated addition number sentences at the bottom, can you draw the picture or use objects at home to help you work out the answers?

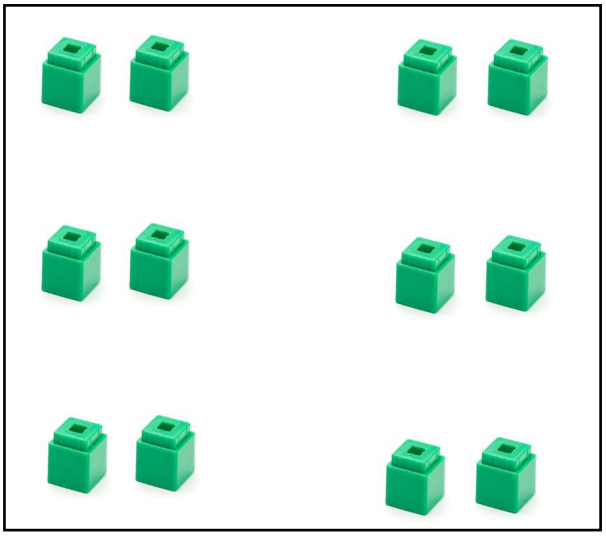

2 + 2 + 2 + 2 + 2 + 2 =

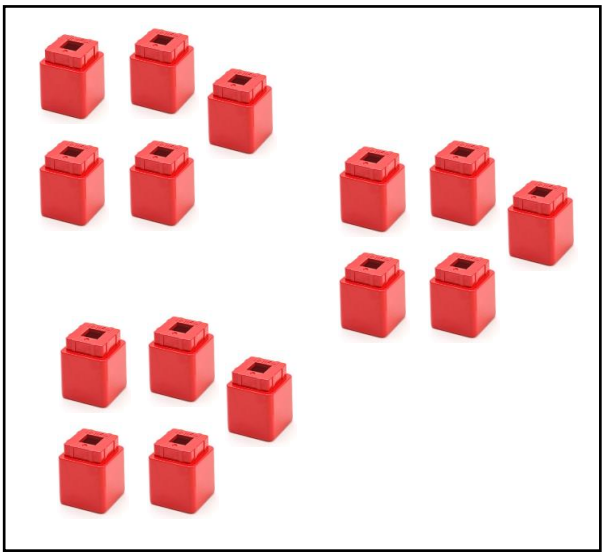

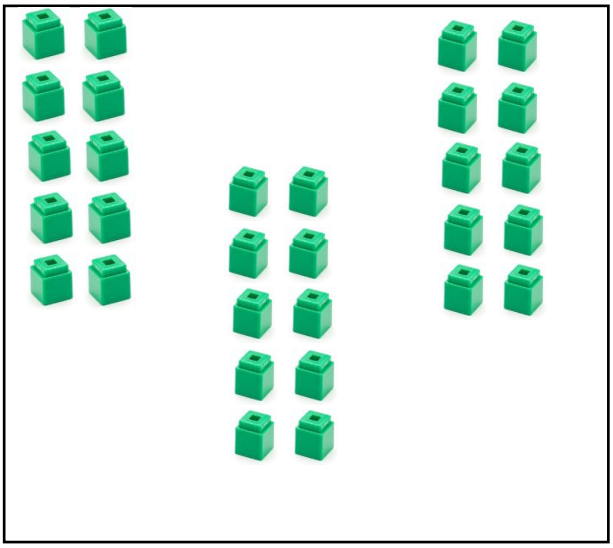

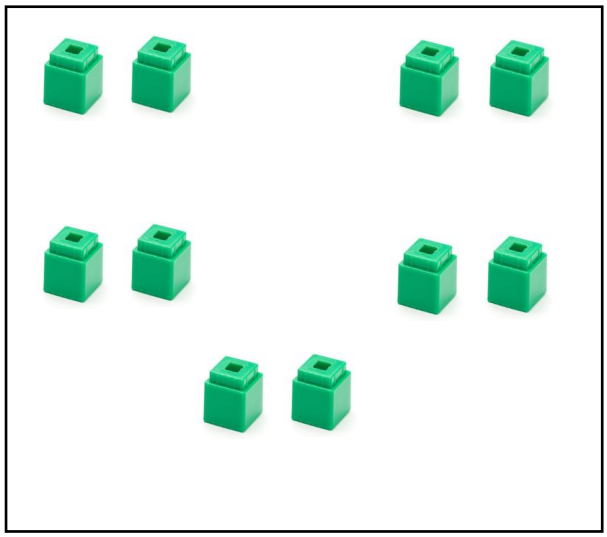

2 + 2 + 2 =

10 + 10 + 10 + 10 =

4 + 4 + 4 =