Comparing sets

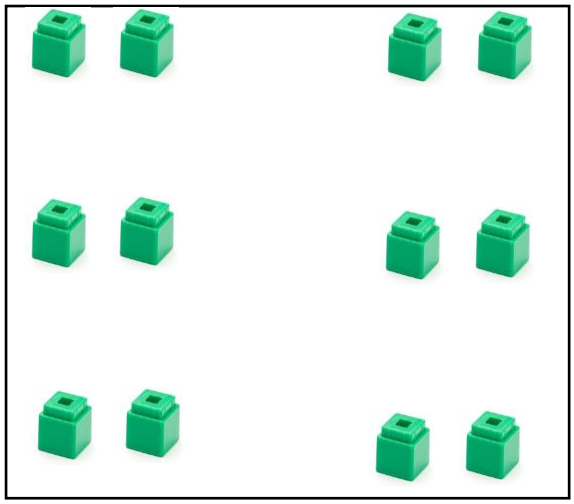

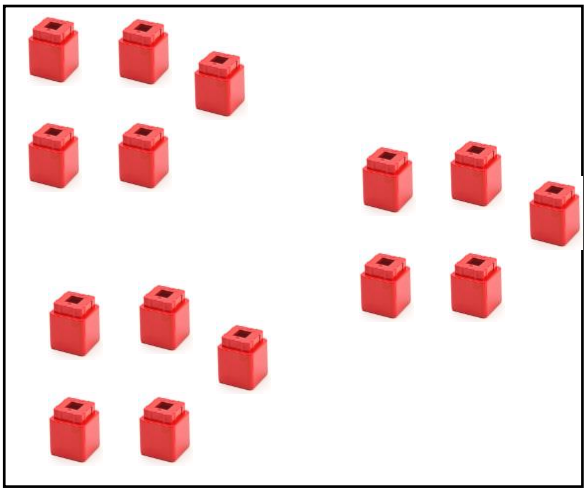

Complete these sentences and use the great than > and less than < symbols to compare these sets.

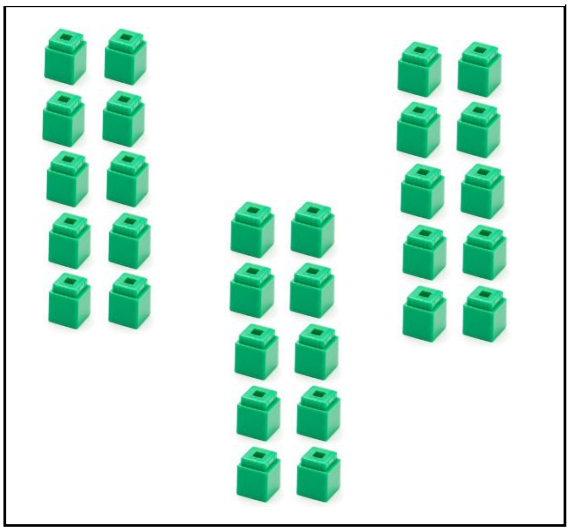

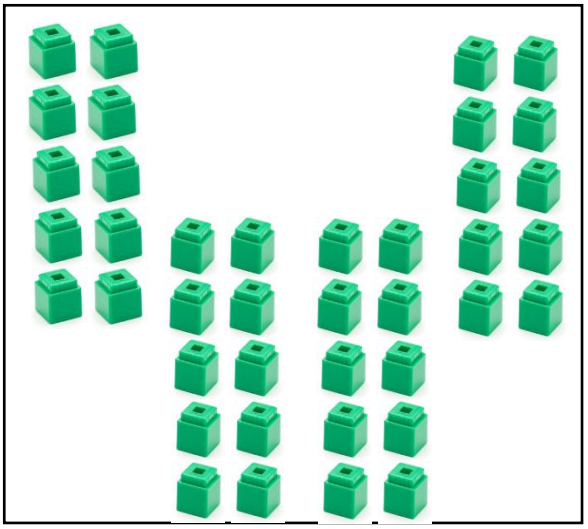

There are _6_ sets of _2_ cubes. So all together there are _12_ cubes.

There are _3_ sets of _5_ cubes. So all together there are ____ cubes.

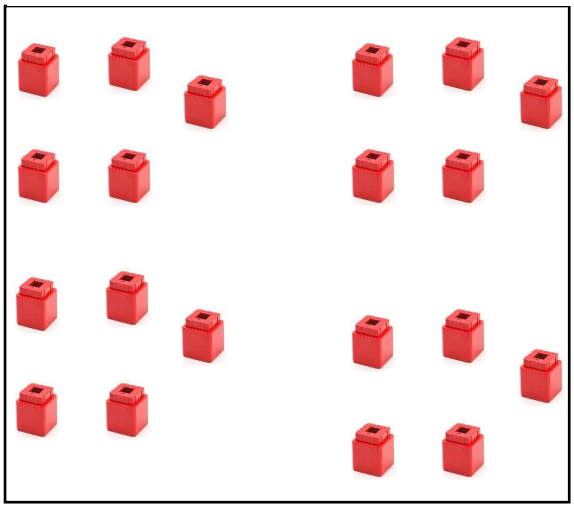

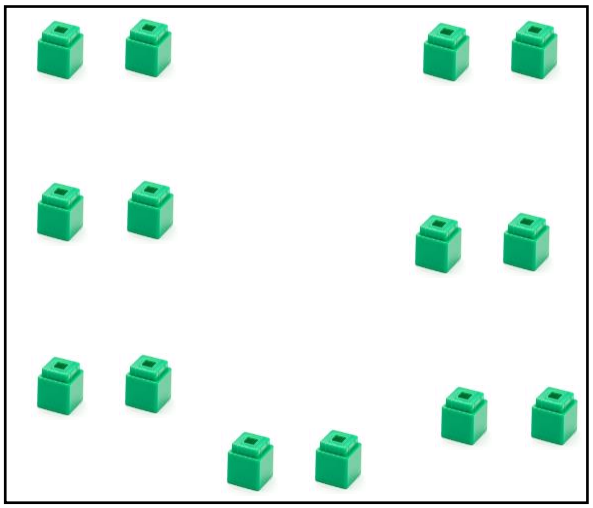

There are ____ sets of ____ cubes. So all together there are ____ cubes.

There are ____ sets of ____ cubes. So all together there are ____ cubes.

There are ____ sets of ____ cubes. So all together there are ____ cubes.

There are ____ sets of ____ cubes. So all together there are ____ cubes.