Thursday 7th May 2020

Ladybird Doubles

Mild

Draw the spots on the other half of the ladybird to solve the double. Complete the sentence underneath.

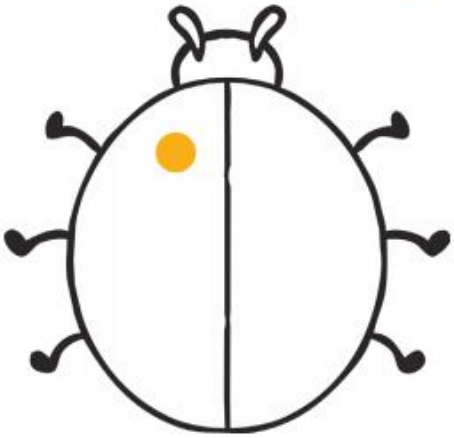

Double 1 is _____

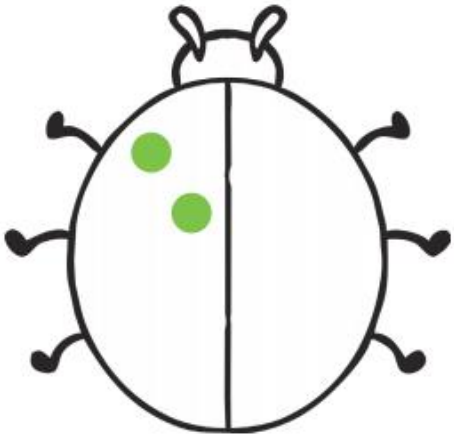

Double 2 is _____

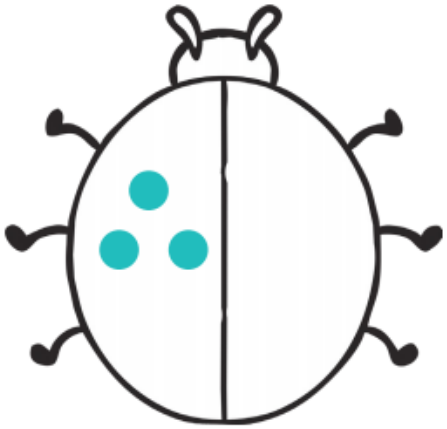

Double 3 is _____

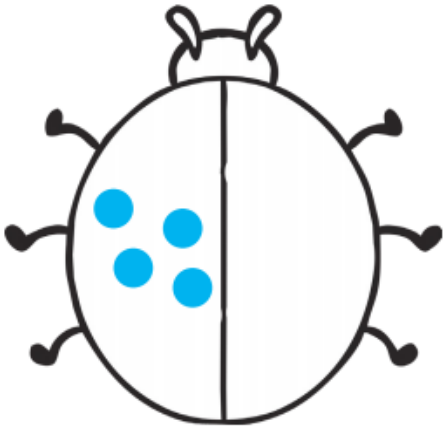

Double 4 is _____

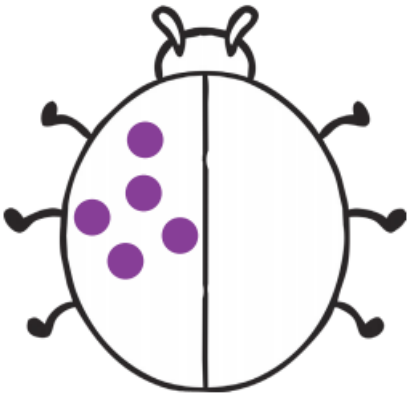

Double 5 is _____

Thursday 7th May 2020

Ladybird Doubles

Spicy

Draw the spots on the other half of the ladybird to solve the double. Complete the number sentence underneath each on. The symbols are done for you.

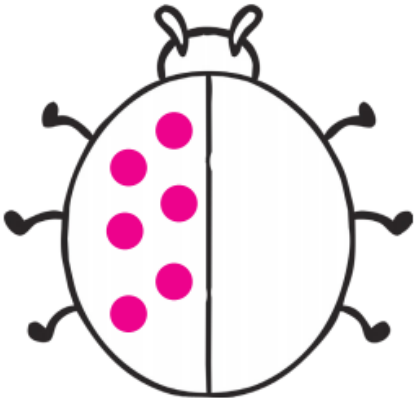

+ =

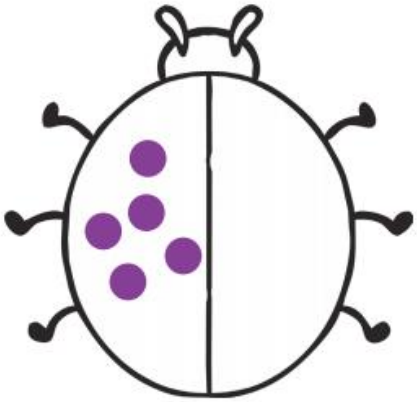

+ =

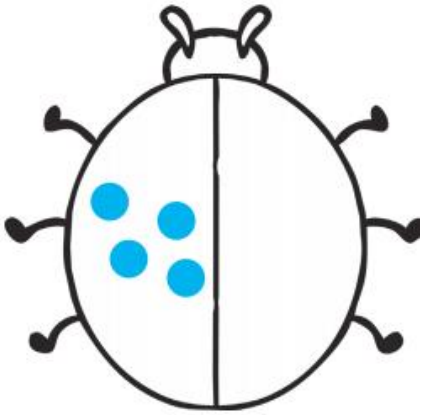

+ =

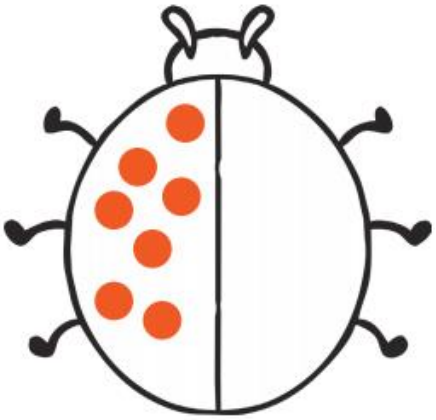

+ =

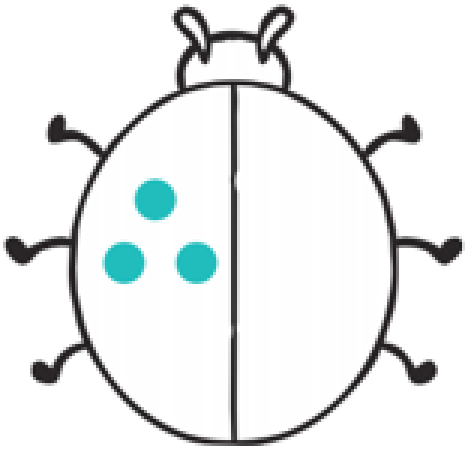

+ =

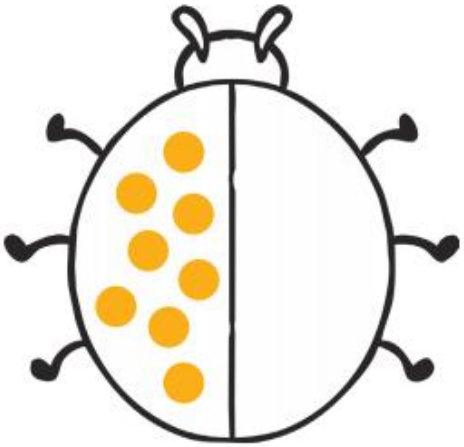

+ =

Thursday 7th May 2020

Ladybird Doubles

Hot

Draw the spots on the other half of the ladybird to solve the double. Write the number sentence underneath to match.

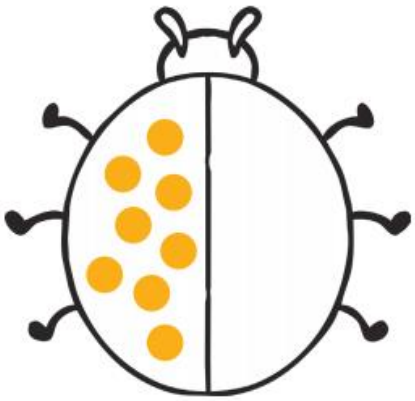

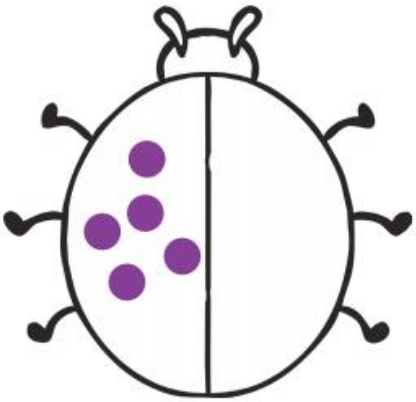

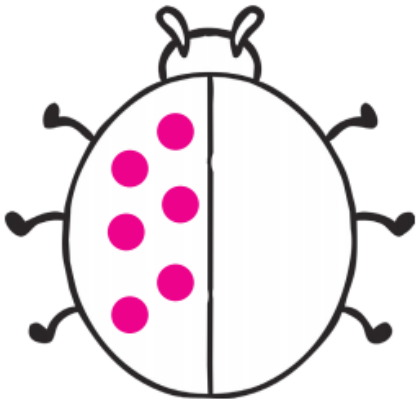

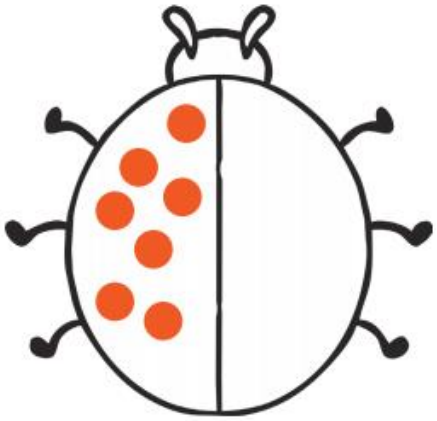

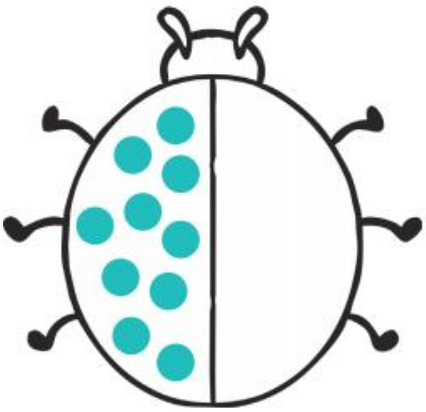

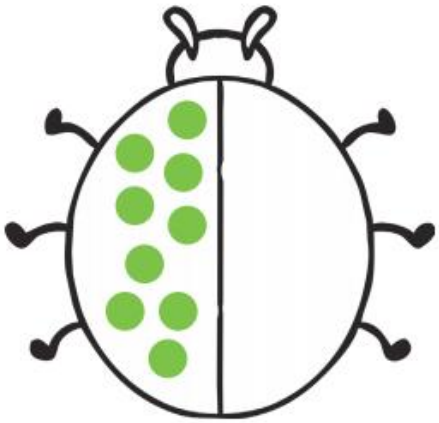