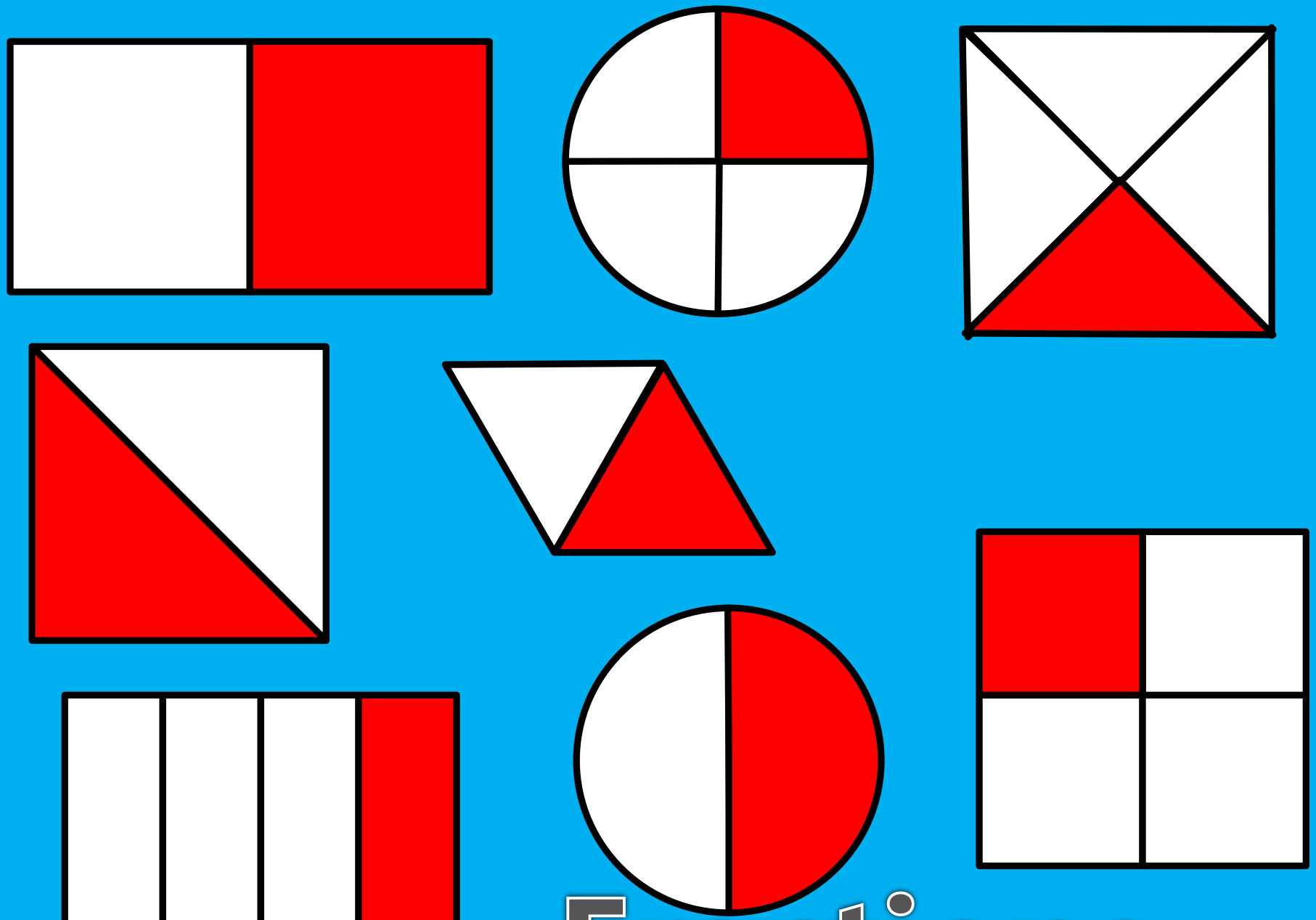

Fractions

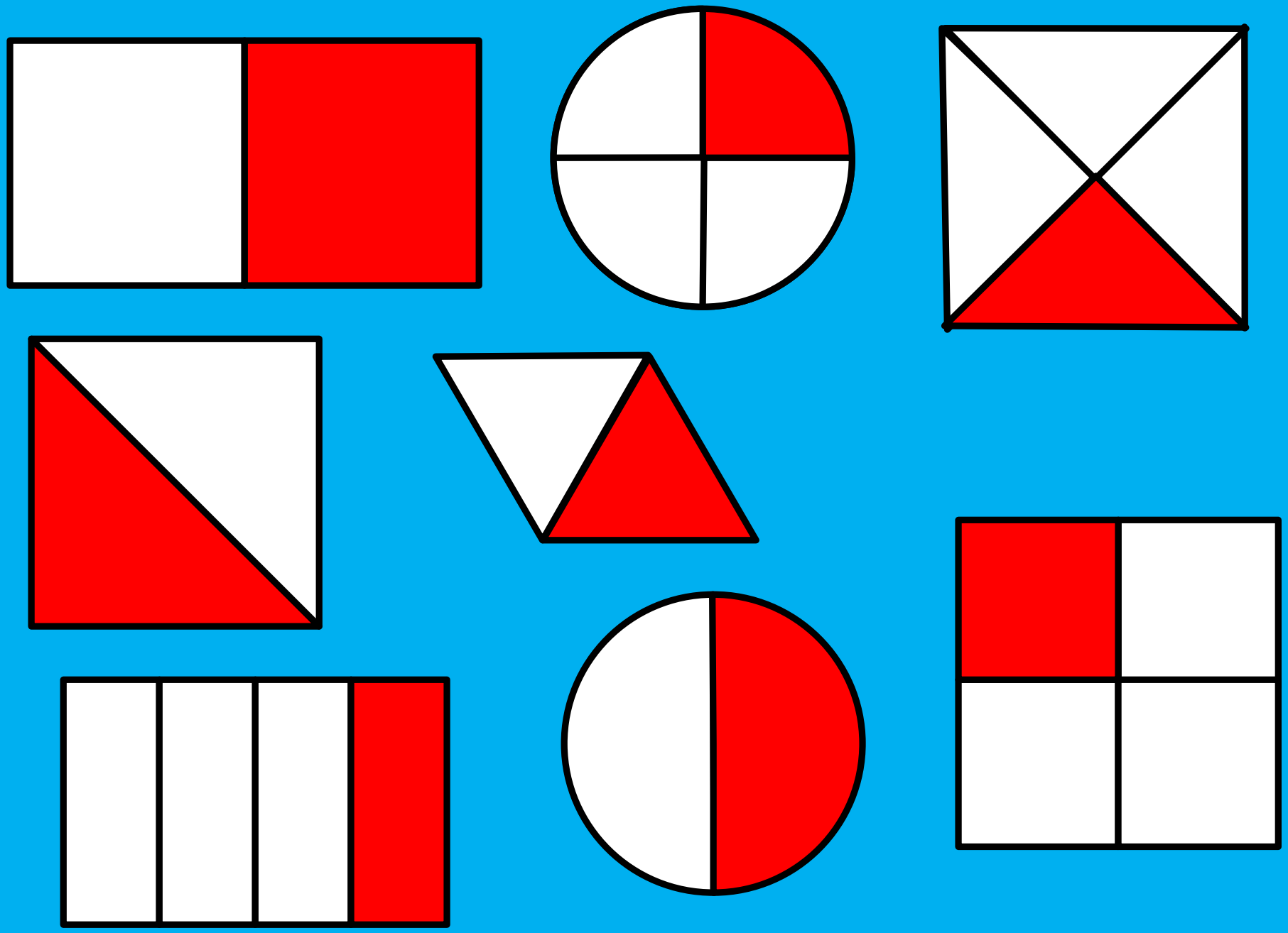

Which symbol says a **half**?

1. $\frac{1}{2}$
2. $\frac{1}{4}$
3. $\frac{2}{4}$

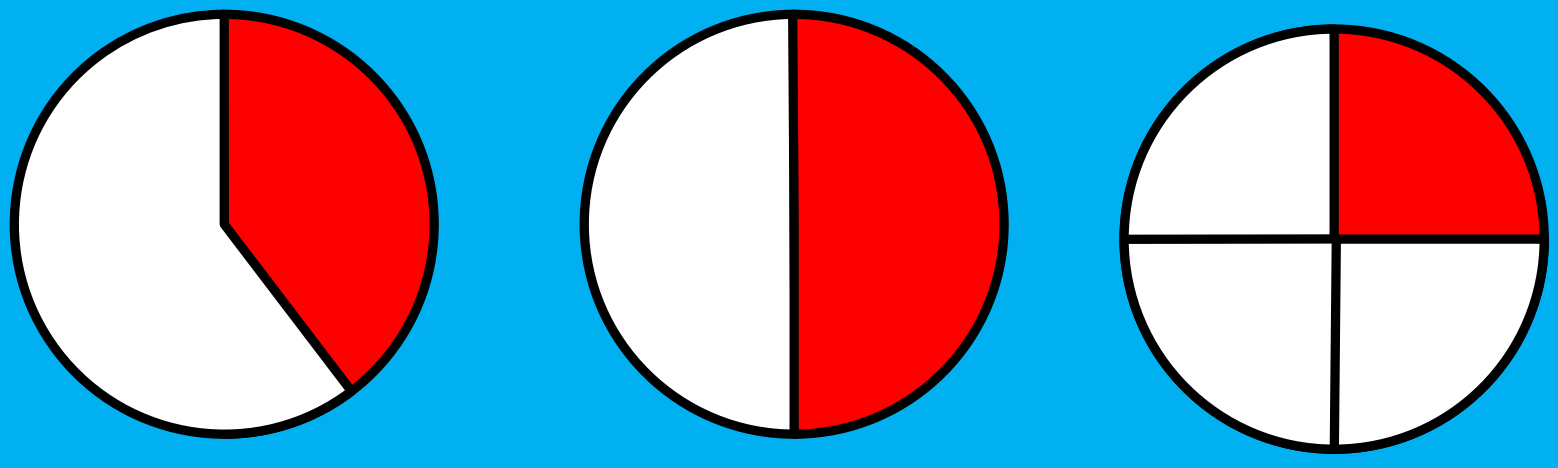

Which symbol says a **quarter**?

1. $\frac{1}{2}$
2. $\frac{1}{4}$
3. $\frac{2}{4}$

1 **2** **3**

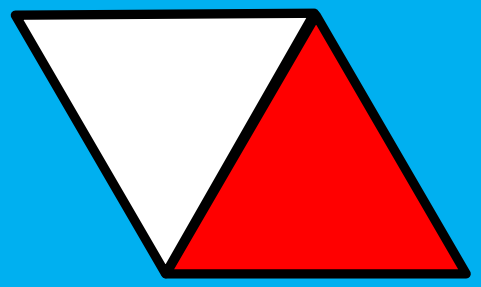

Which picture shows $\frac{1}{2}$?

1

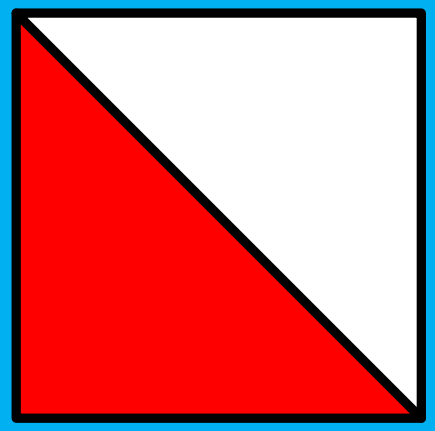

2

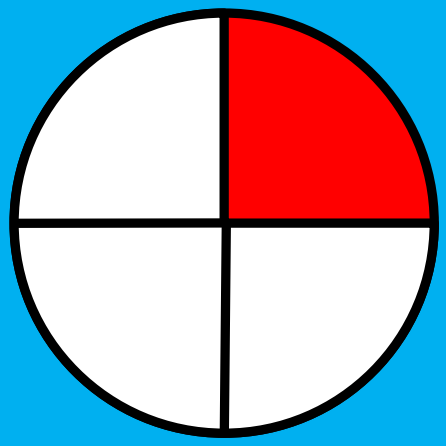

3

Which picture shows $\frac{1}{4}$?

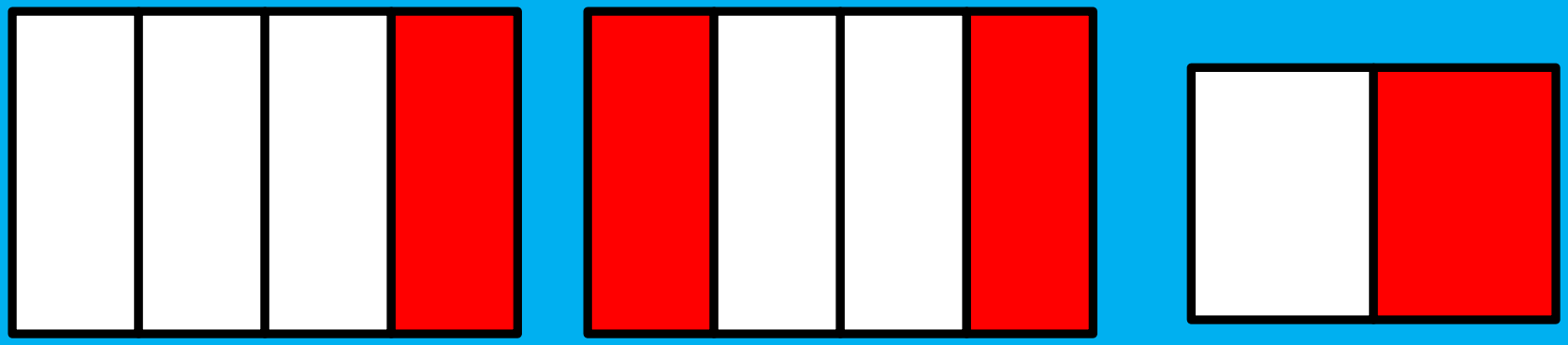

1 **2** **3**

Which picture shows $\frac{1}{4}$?

Which shape shows $\frac{1}{2}$?

1.

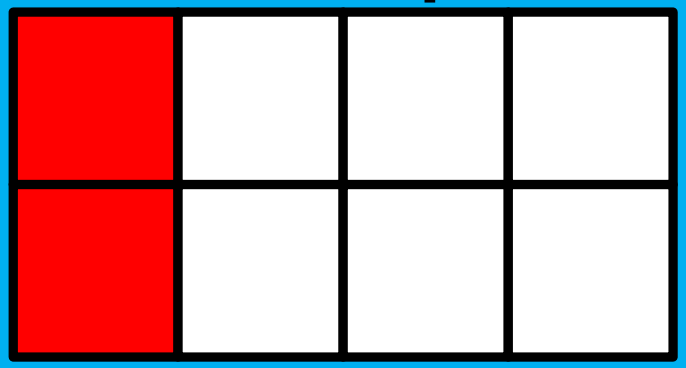

2.

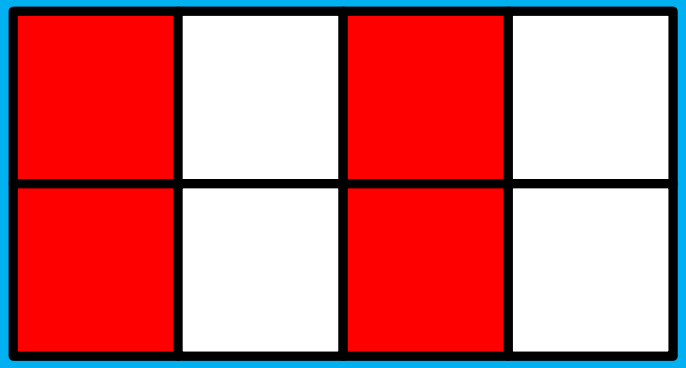

3.

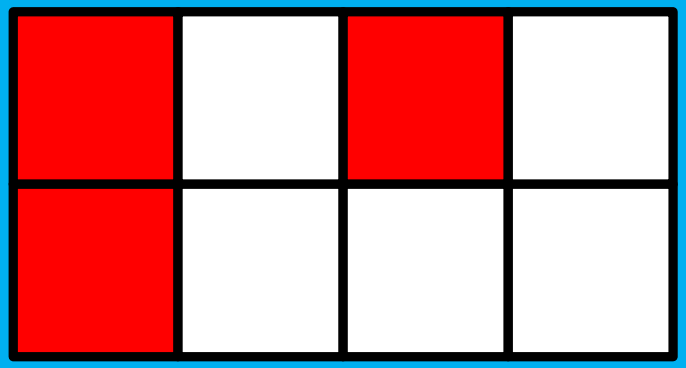

How can we make $\frac{1}{2}$?

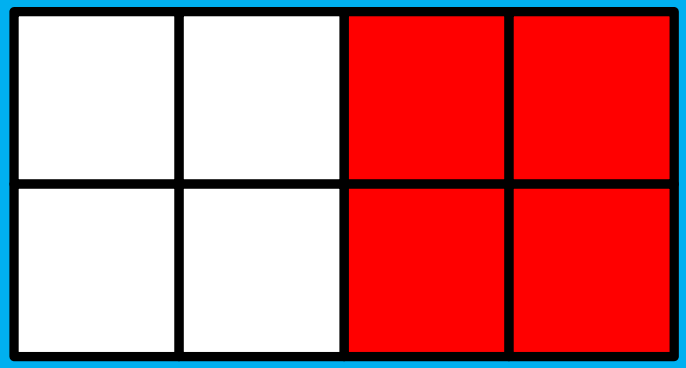

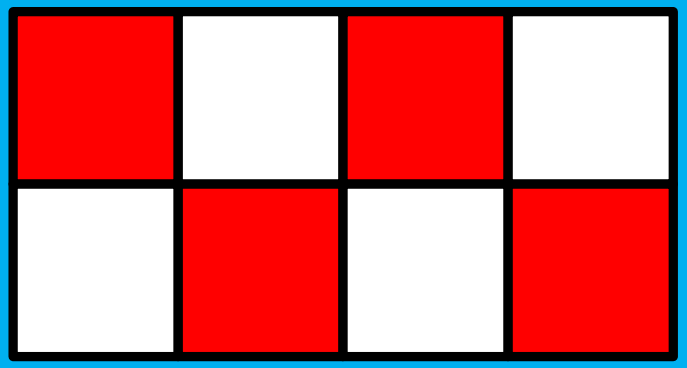

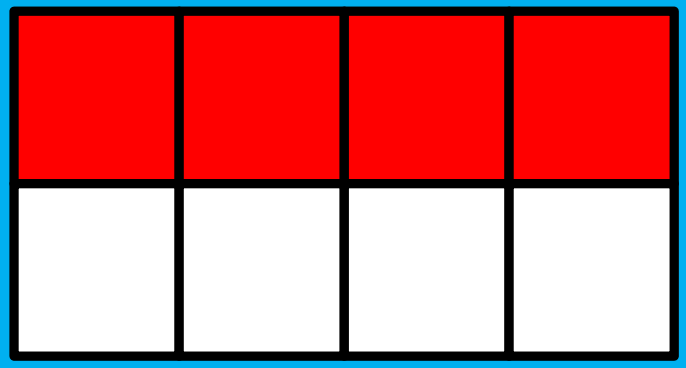

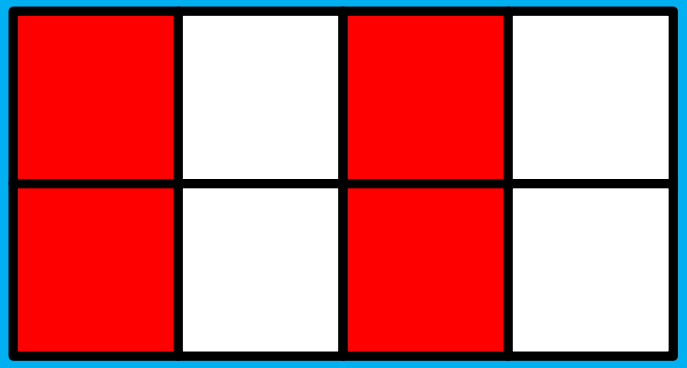

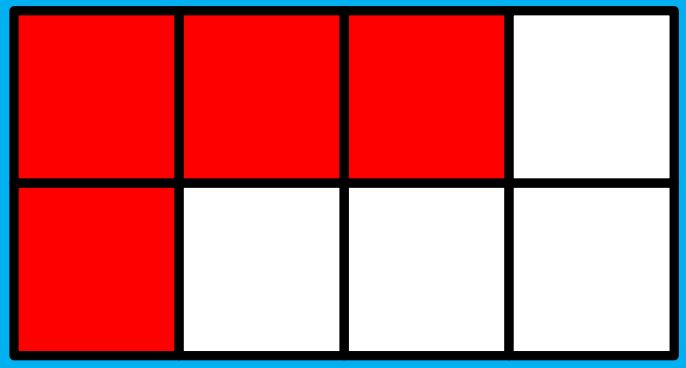

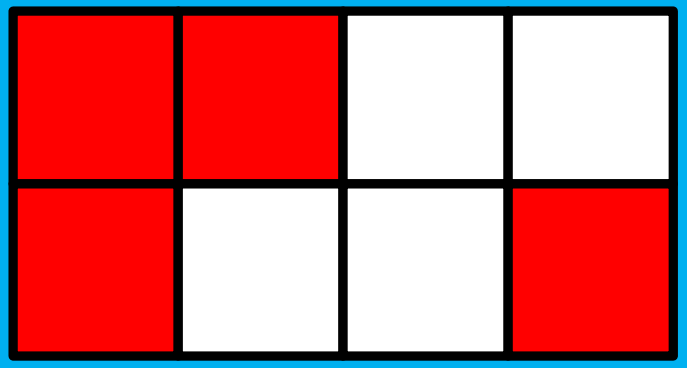