Today you are going to make total amounts and work out change.

Create some different recipes and work out how much they will cost, using the price list.

For each recipe, work out how much change you would get from £1

Smoothie shop price list

ice	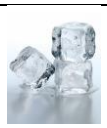	5p per cube
apple juice	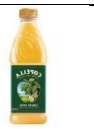	20p per 50ml
orange juice	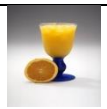	34p per 50ml
mango	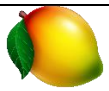	10p per spoonful
strawberries	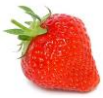	12p each
raspberries	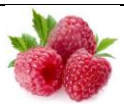	16p each
bananas	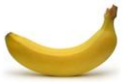	7p for $\frac{1}{2}$
melon	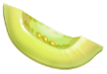	23p a slice